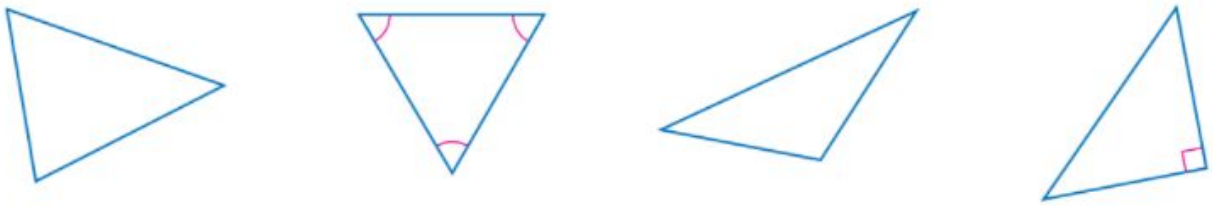

*Be as specific as possible!

1. Classify the following triangles by angles:

a.

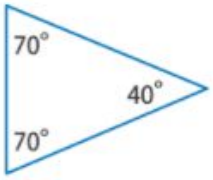

c.

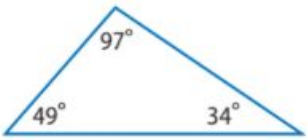

b.

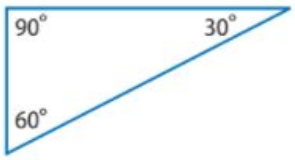

d.

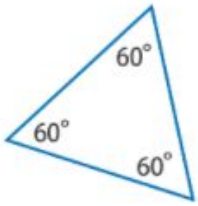

2.

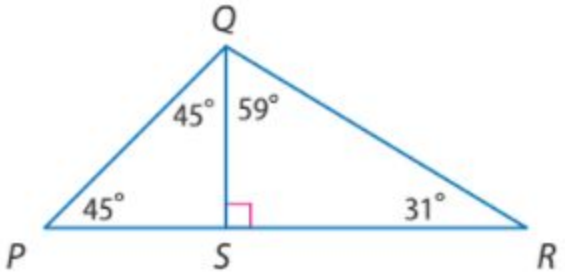

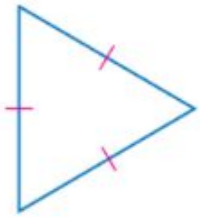

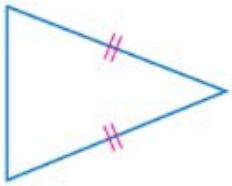

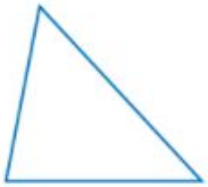

Classify ΔPQR by angles:

3.

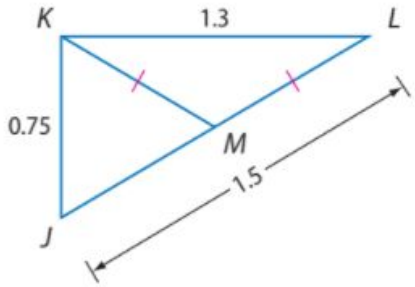

If point m is a midpoint of $\overline{JL}$, classify the triangles by its sides:

4.

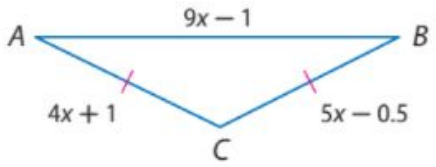

Find the measures of the sides of the isosceles triangle below:

5.

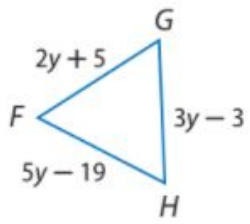

Find the measures of the sides of the equilateral triangle below: