Name: _____ Date: _____ Period: _____

Geometry CC Final Exam Review

1. Fill in the flow chart below with the properties that belong to each polygon.

Parallelogram:

1.

2.

3.

4.

5.

Rectangle:

1.

2.

Rhombus:

1.

2.

3.

Square

2.

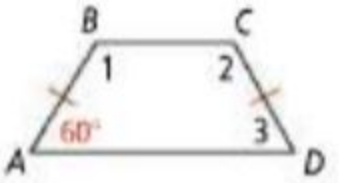

Find the measure of each numbered angle:

3.

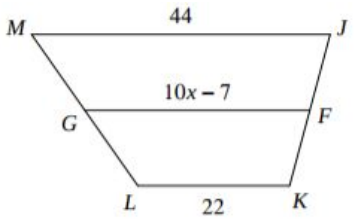

Find the value of x

4.

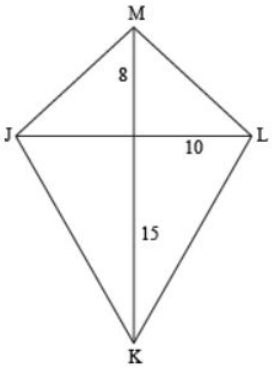

Calculate the perimeter of the kite below:

5. A triangle has one side of length 10 and another of length 6. Describe the possible lengths of the third side.

6.

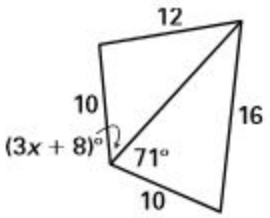

Use the Hinge Theorem or its converse and properties of triangles to write and solve an inequality to describe a restriction on the value of x.

7.

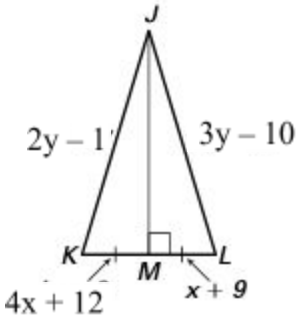

Find the value of x and y. Then find the following lengths: JK, KM, KL, JM

x: _____

y: _____

JK: _____

KM: _____

KL: _____

JM: _____

8.

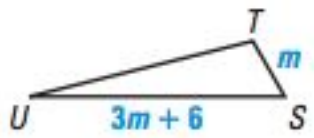

The ratio of SU: ST is 4:1, solve for m.

m = _____

9. Find the geometric mean of the two numbers, write answers as simplified radicals.
   a). 4 and 25 b). 3 and 16

10. Use the diagram to find the unknown length.
   a)

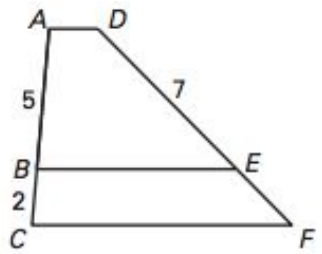

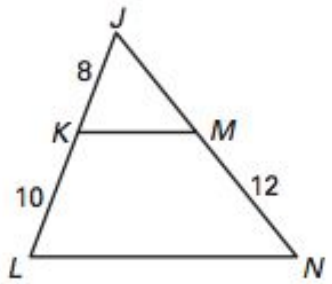

. $\frac{AB}{AC} = \frac{DE}{DF}$. Find EF b). $\frac{JK}{KL} = \frac{JM}{MN}$. Find JN

EF = _____ JN = _____

11.

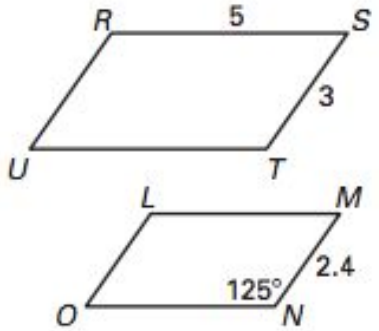

Use the diagram below. ▱RSTU ~ ▱LMNO.

a). Find the scale factor of ▱RSTU ~ ▱LMNO. _____

b). Find the length of $\overline{NO}$. _____

c). Find the measure of ∠U. _____

d). Find the perimeter of ▱LMNO. _____

e). Find the perimeter of ▱ RSTU to the perimeter of ▱LMNO . _____

12.

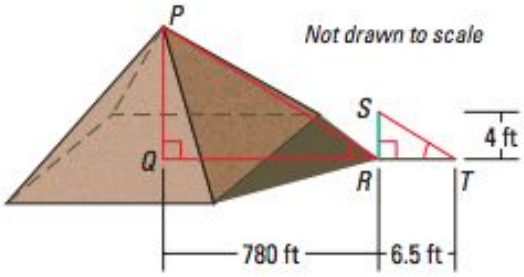

The Greek mathematician Thales (640-546 B.C.) calculated the height of the Great Pyramid in Egypt by placing a rod at the tip of the pyramid's shadow and using similar triangles. Find the height of the Great Pyramid.

13. Find the value of the variable.

a).

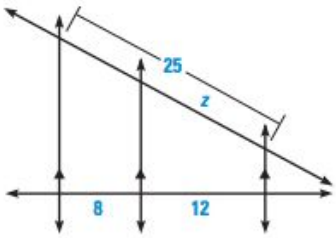

b).

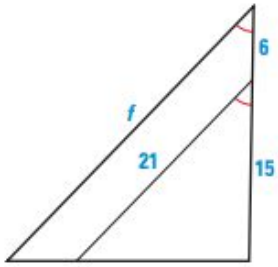

c).

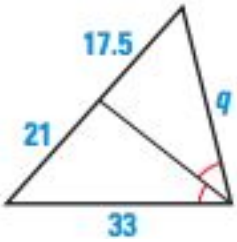

z = _____ t = _____ q = _____

14. Decide whether the numbers can represent the side lengths of a triangle. If they can, classify the triangle as acute, right, or obtuse.

a). 5, 12, 13 b). 20, 21, 28 c). $\sqrt{8}$, 4, 6 d). 10, $\sqrt{13}$, 12

Triangle: _____ Triangle: _____ Triangle: _____ Triangle: _____

Classify: _____ Classify: _____ Classify: _____ Classify: _____

15. Solve the right triangle. Round decimals to the nearest tenth.

a).

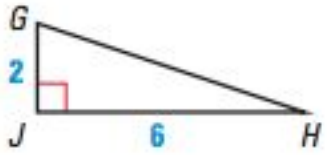

b).

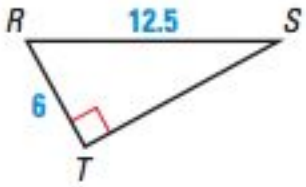

c).

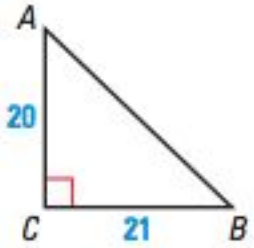

GH = _____ ST = _____ AB = _____

∠G = _____ ∠R = _____ ∠A = _____

∠H = _____ ∠S = _____ ∠B = _____

16. Find the sine, cosine, and the tangent of the acute angles of the triangle. Express each value as a decimal rounded to four places.

a).

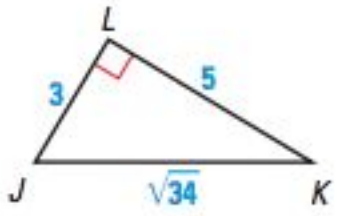

b).

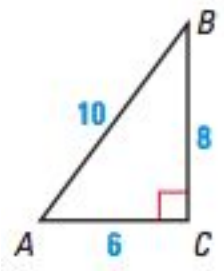

sin J = _____ sin K = _____ sin A = _____ sin B = _____

cos J = _____ cos K = _____ cos A = _____ cos B = _____

tan J = _____ tan K = _____ tan A = _____ tan B = _____

17. The altitude of an equilateral triangle is 12 centimeters Find the perimeter of the triangle.

18. The hypotenuse of an isosceles right triangle is 16 centimeters. Find the area of the triangle.

Area of Polygons and Circles

a) Circumference Formula:

b) Area Formula:

19. Find the sum of the measures of the interior angles of the indicated convex polygon.

a) Dodecagon

b) 24-gon

20. Find the value of n for each regular n-gon described.

a) Each interior angle of the regular n-gon has a measure of 162°.

b) Each exterior angle of the regular n-gon has a measure of 5°.

21.

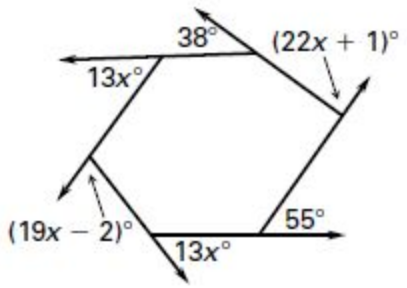

Find the value of x, and the measure of the missing angles.

22.

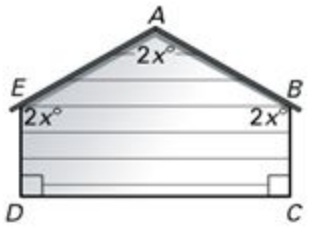

The side view of a storage shed is shown below. Find the value of x. Then determine the measure of each angle.

23. Find the circumference of the circle with an area of 64π mi^2

24. Find the area of a circle with circumference of 6π yards.

25.

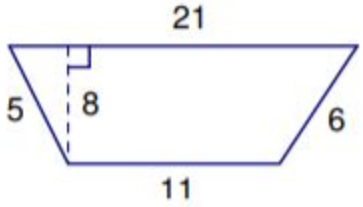

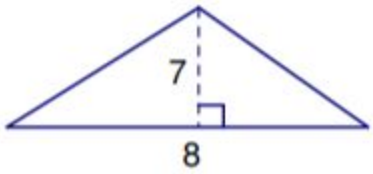

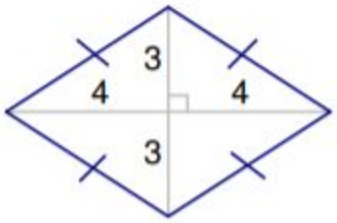

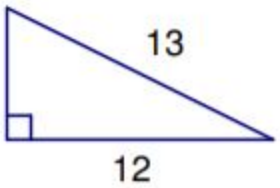

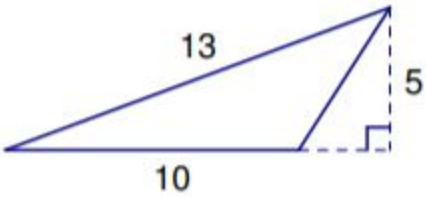

Find the area of the figures below:

26. Define a polyhedron.

27. Find the volume, lateral area, and surface area of each solid.

a)

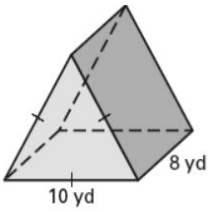

b)

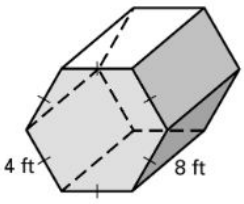

c).

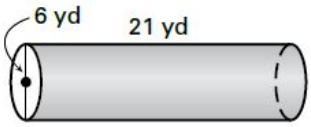

28. Find the volume, lateral area, and surface area of each solid.

a)

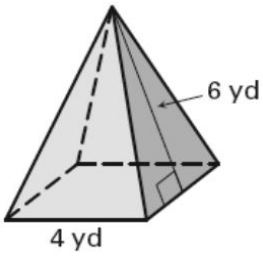

b)

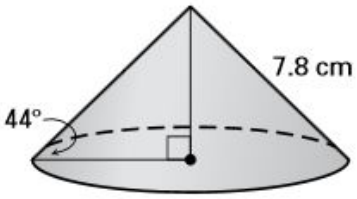

29.

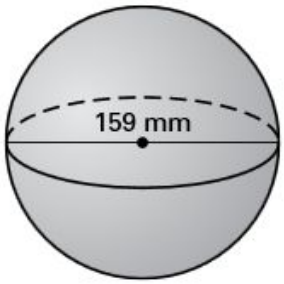

Find the volume and surface area of the sphere.

30. Two similar prisms have a scale factor of 4 : 17. The larger prism has a volume of 147,390 cubic yards. Find the volume of the smaller prism.

31.

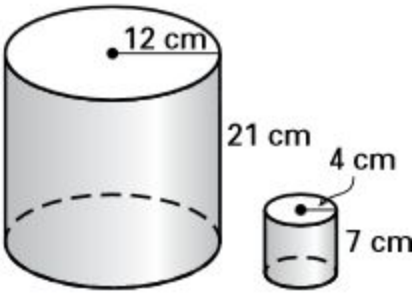

What is the ratio of the height of the larger cylinder to the height of the smaller cylinder?

What is the ratio of the radius of the larger cylinder to the radius of the smaller cylinder?

Find the ratio of the circumference of the bases.

Find the ratio of the surface areas of the cylinders.

Find the ratio of the volumes of the cylinders.